Name: _____ Date: _____

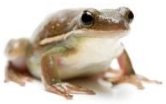

Life Cycle of a Frog

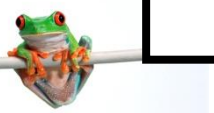

Stage 1: _____

Stage 2: _____

Stage 3: _____

Stage 4: _____